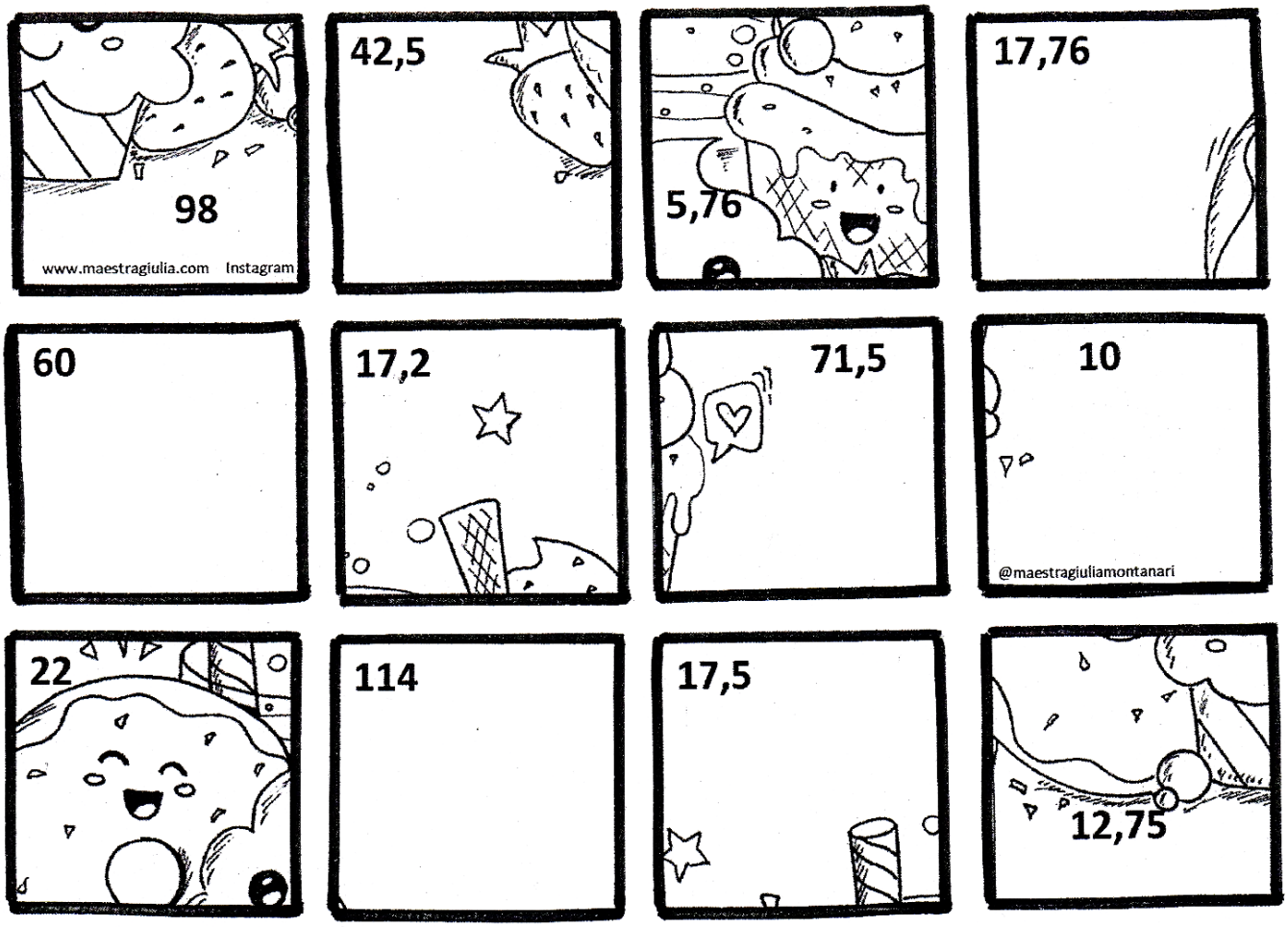

Scopri il valore di ogni percentuale e ricomponi il puzzle

50 % di 120	25 % di 70	20 % di 86	60 % di 190
74 % di 24	10 % di 220	18 % di 32	55 % di 130
85 % di 50	15 % di 85	70 % di 140	10 % di 100